Math Geometry 1_9

Student Name:_____ Date:_____

1.

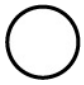

Which is the same shape and size?

A. 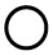

B. 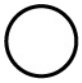

C. 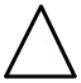

2.

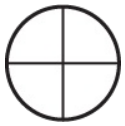

How many equal parts?

A. 1

B. 4

C. 3

3.

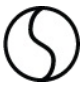 =

A. 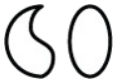

B. 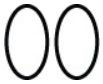

C. 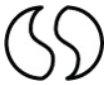

4.

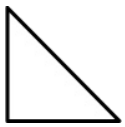

How many sides?

A. 3

B. 2

C. 4

5.

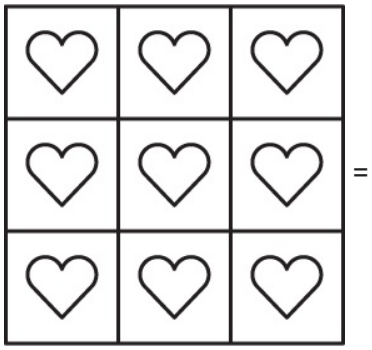

A. 4 × 3

B. 3 × 3

C. 3 + 4

6.

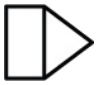

Which shapes make this one?

A. 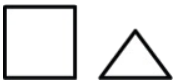

B. 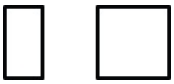

C. 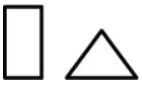

7.

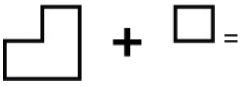

A. 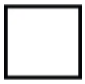

B. 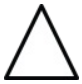

C. 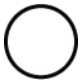

8.

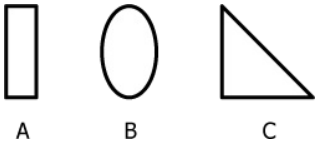

Which has no edges?

A. A

B. B

C. C

9.

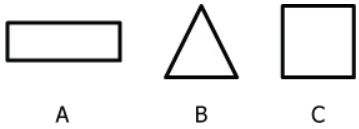

Which has the fewest sides?

A. A

B. B

C. C

10.

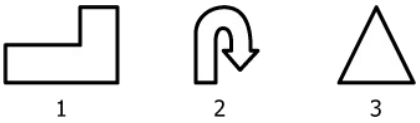

Which shape is the same on both sides?

A. 2

B. 1

C. 3

11.

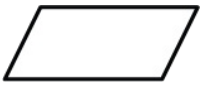

Which shapes make this one?

A. 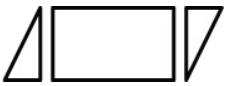

B. 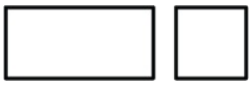

C. 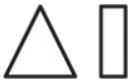

12.

Which one is NOT 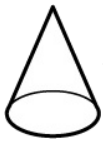 ?

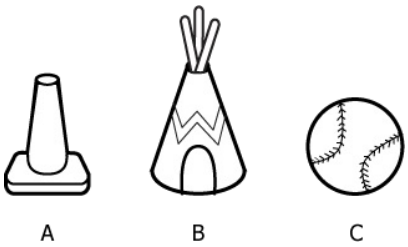

A. A

B. B

C. C

13.

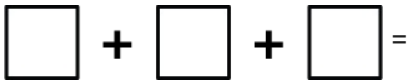

A. 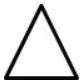

B. 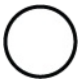

C. 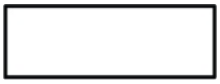

14.

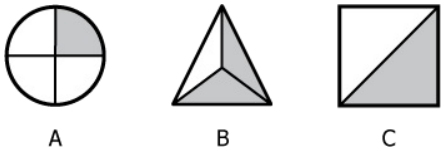

Which shape is $\frac{1}{2}$ shaded?

A. A

B. B

C. C

15.

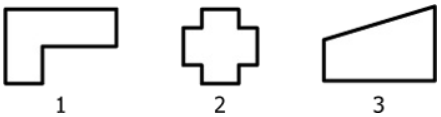

Which shape is the same on both sides?

A. 1

B. 3

C. 2

16.

Which has 4 sides?

A. 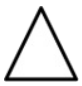

B. 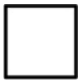

C. 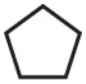

© 2013 University of Oregon