Math Geometry 3_6

Student Name:_____ Date:_____

1.

Which is an octagon?

A. 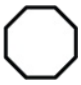

B. 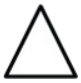

C. 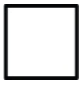

2.

Which make 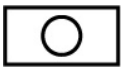 ?

A. 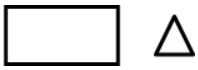

B. 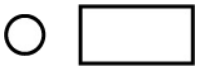

C. 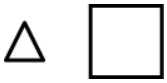

3.

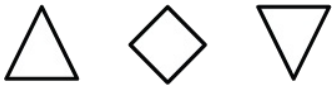

Which is NOT a triangle?

A. 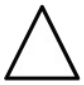

B. 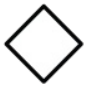

C. 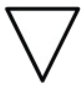

4.

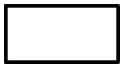 = ___

A. 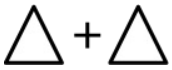

B. 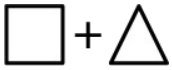

C. 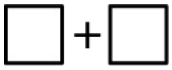

5.

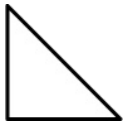

This is a right triangle.

How many right angles?

A. 3

B. 2

C. 1

6.

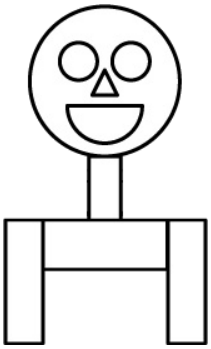

The arms are ___.

A. rectangles

B. triangles

C. squares

7.

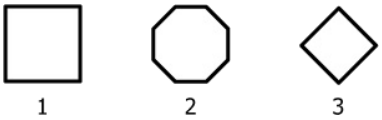

Which have 4 sides?

A. 1 & 2

B. 1 & 3

C. 2 & 3

8.

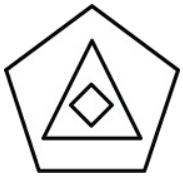

Which shapes are here?

A. rectangle, triangle, circle

B. square, circle, triangle

C. square, triangle, pentagon

9.

Which toy looks like a rectangle?

A. 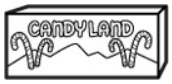

B. 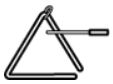

C. 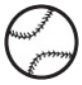

10.

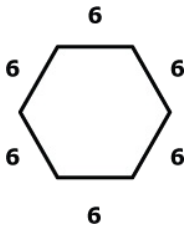

How far is it around this shape?

A. 18

B. 36

C. 6

11.

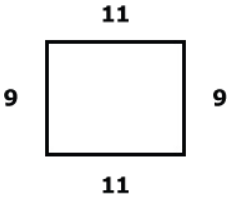

How far is it around this block?

A. 99

B. 32

C. 40

12.

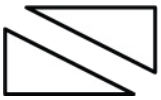

What shape can the triangles make?

A. pentagon

B. rectangle

C. hexagon

13.

Which is a hexagon?

A. 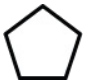

B. 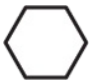

C. 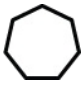

14.

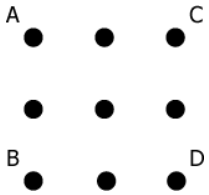

A shape has lines:

B to C, C to D, and D to B.

What is the shape?

A. rectangle

B. square

C. triangle

15.

N

How many angles does this 'N' shape have?

A. 2

B. 1

C. 4

16.

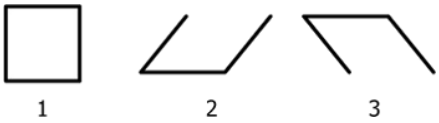

Which is closed?

A. 1

B. 3

C. 2

© 2013 University of Oregon