Math Geometry K_4

Student Name:_____ Date:_____

1.

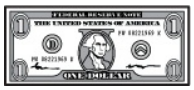

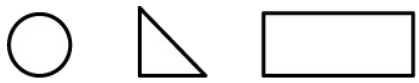

Which is the same shape?

A B C

A. A

B. B

C. C

2.

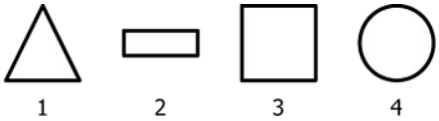

1 2 3 4

Which is a triangle?

A. 4

B. 3

C. 1

3.

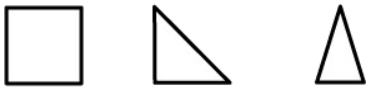

1 2 3

Which is not like the others?

A. 1

B. 3

C. 2

4.

Find the square.

A. 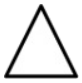

B. 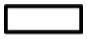

C. 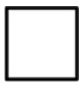

5.

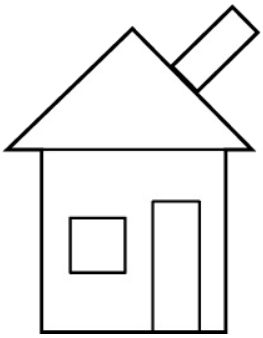

How many squares?

A. 1

B. 3

C. 2

6.

Which is a heart?

A. 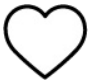

B. 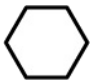

C. 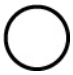

7.

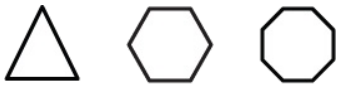

Which has 8 sides?

A. 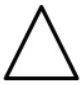

B. 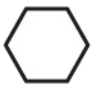

C. 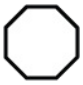

8.

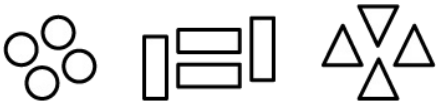

A B C

Where does 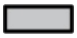 go?

A. A

B. B

C. C

9.

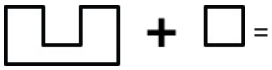

A. 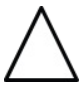

B. 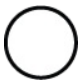

C. 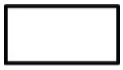

10.

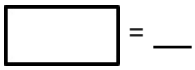

A. 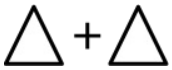

B. 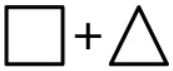

C. 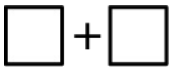

11.

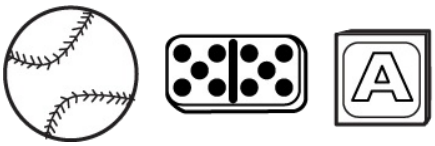

ball, domino, block

Which has 4 equal sides?

A. block

B. domino

C. ball

12.

Which toy looks like a rectangle?

A. 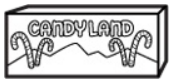

B. 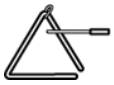

C. 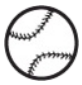

13.

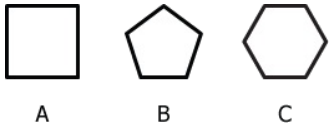

Which is a pentagon?

A. A

B. B

C. C

14.

Which has 5 sides?

A. 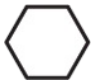 hexagon

B. 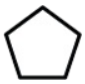 pentagon

C. 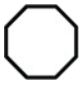 octagon

15.

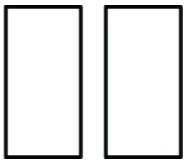

What shape can the rectangles make?

A. square

B. hexagon

C. triangle

16.

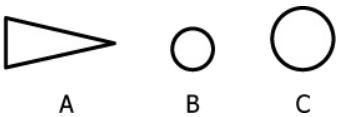

Which is different?

A. A

B. B

C. C

© 2013 University of Oregon