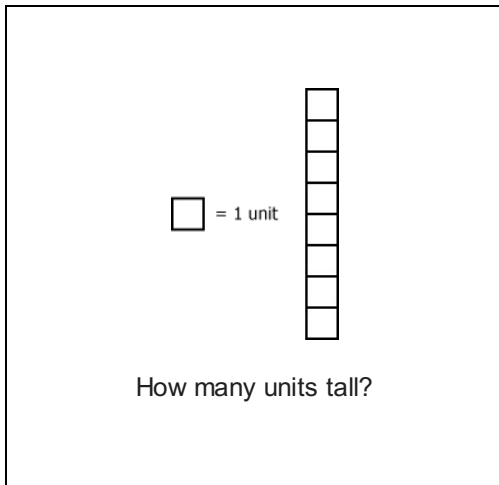


Math Measurement 2_2

Student Name: _____

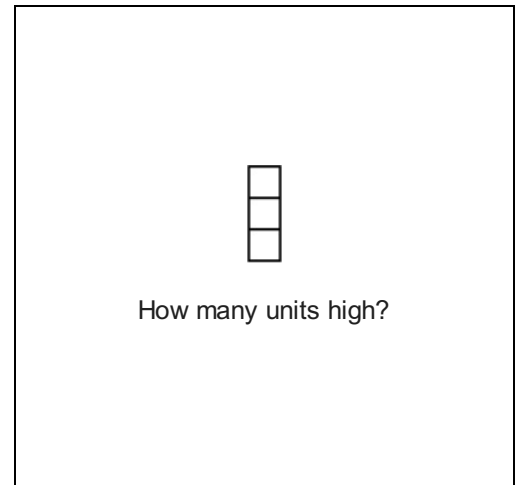
Date: _____

1.



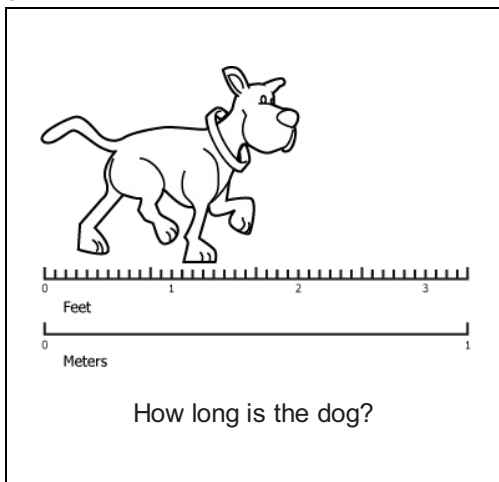
- A. 10
- B. 8
- C. 9

2.



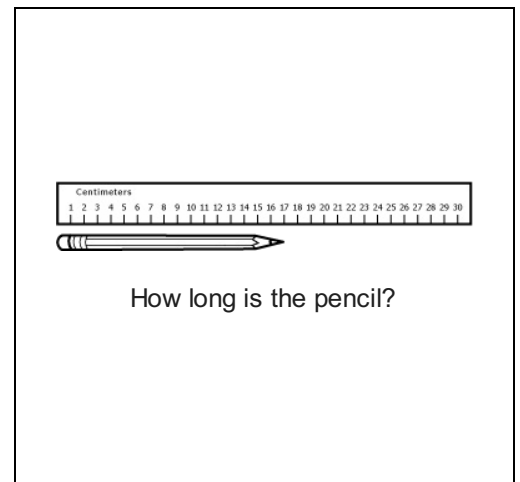
- A. 2
- B. 4
- C. 3

3.



- A. 1 m
- B. 3 ft
- C. 2 ft

4.



- A. 17 cm
- B. 18 cm
- C. 16 cm

5.

52 weeks ___ 1 year

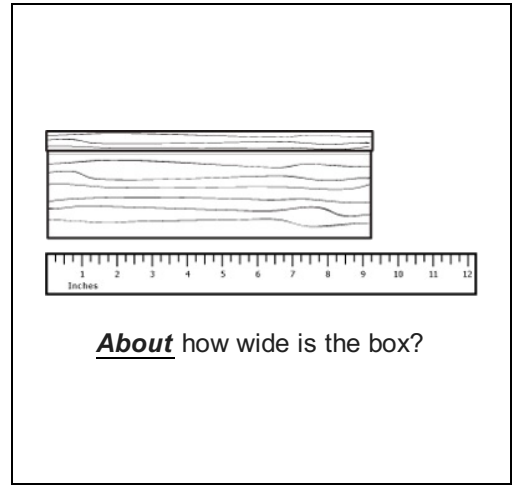
- A. <
- B. >
- C. =

7.

To measure how long a truck is you would use:

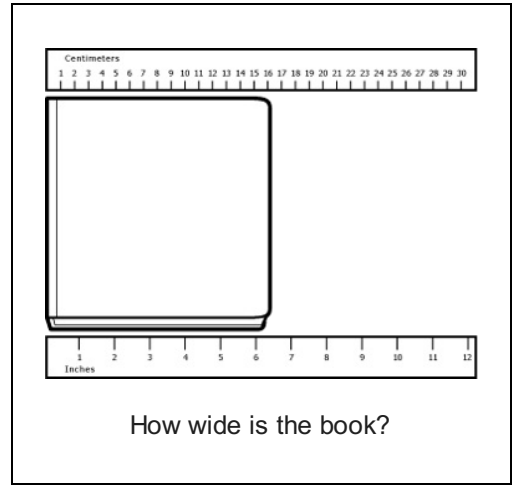
- A. miles
- B. centimeters
- C. feet

6.



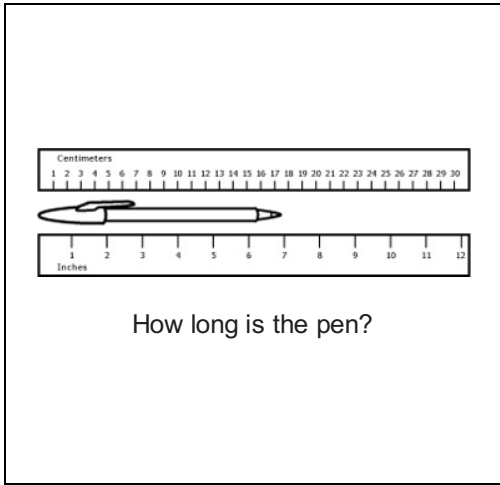
- A. 10 in
- B. 9 in
- C. 8 in

8.



- A. 8 in
- B. 16 cm
- C. 14 cm

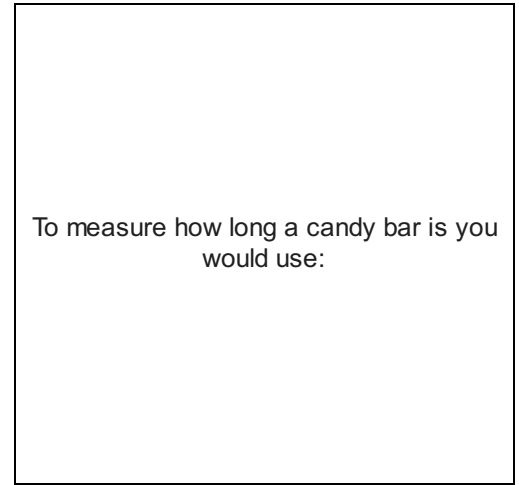
9.



How long is the pen?

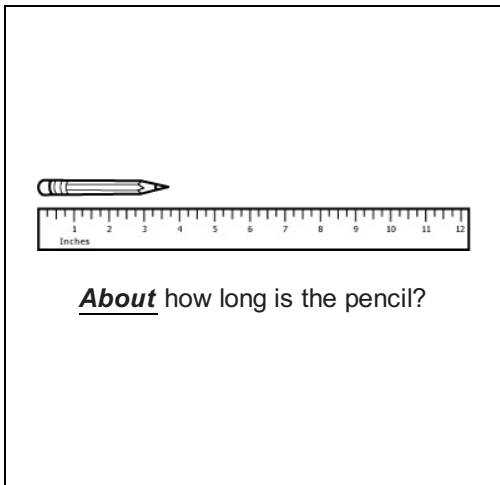
- A. 20 cm
- B. 7 in
- C. 6 in

10.



- A. meters
- B. inches
- C. feet

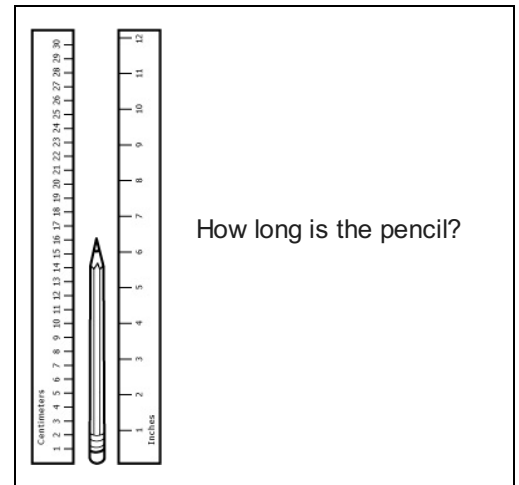
11.



About how long is the pencil?

- A. 3 in
- B. 5 in
- C. 4 in

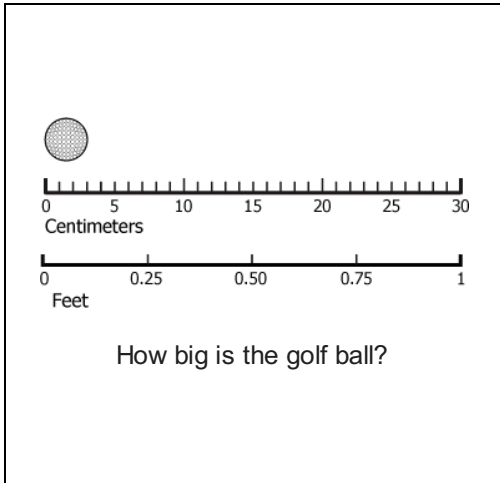
12.



How long is the pencil?

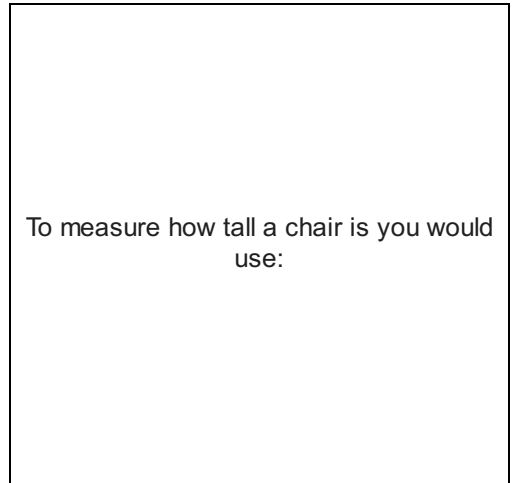
- A. 15 cm
- B. 16 cm
- C. 6 in

13.




- A. 2 in
- B. 3 cm
- C. 5 cm

14.



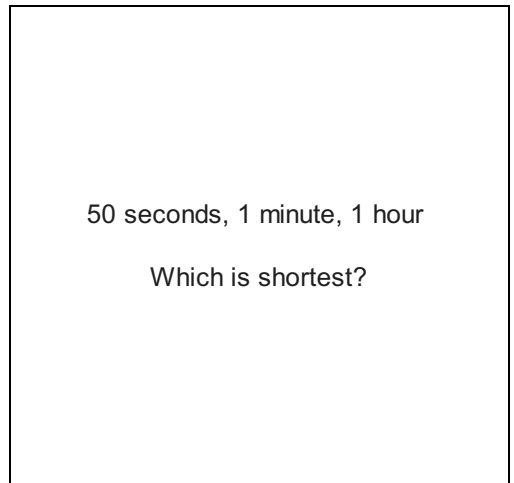
- A. meters
- B. kilometers
- C. inches

15.



- A. 2:40
- B. 2:45
- C. 8:10

16.



- A. 1 hour
- B. 50 seconds
- C. 1 minute