Math Measurement 4_7

Student Name:_____ Date:_____

1.

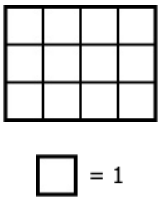

How many squares?

A. 3

B. 12

C. 4

2.

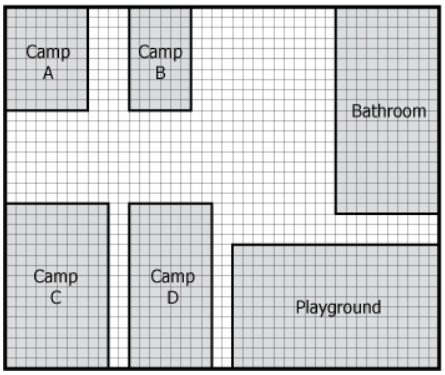

Which Camp has the greatest area?

A. Camp C

B. Camp A

C. Camp D

3.

How many 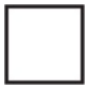 fit in

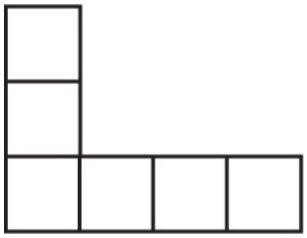

?

A. 4

B. 2

C. 6

4.

How many 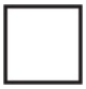 fit in

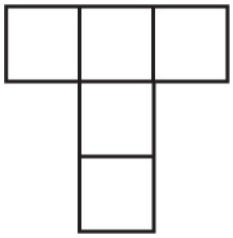

?

A. 2

B. 5

C. 3

5.

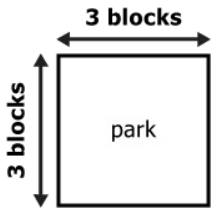

Area of Park = ___ sq. blocks

A. 12

B. 9

C. 6

6.

Car Sales

Month	Cars Sold
1	20
2	15
3	18
4	12

How many cars sold in month 4?

A. 12

B. 15

C. 18

7.

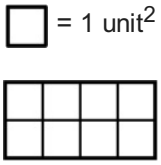

= 1 unit^2

Area = ___ units^2

A. 8

B. 10

C. 9

8.

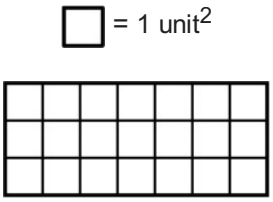

= 1 unit^2

Area = ___ units^2

A. 21

B. 14

C. 12

9.

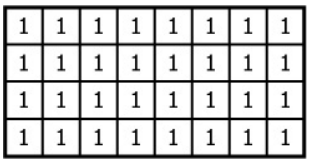

Area = ___ units^2

A. 12

B. 32

C. 24

10.

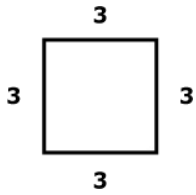

Area = ___

A. 33

B. 3 + 3

C. 3 × 3

11.

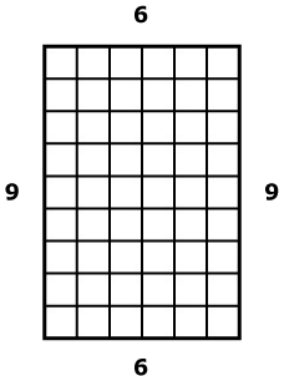

Area = ___

A. 6 + 9

B. 6 × 9

C. 9 − 6

12.

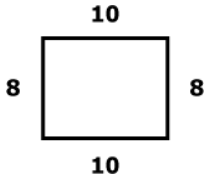

Perimeter = ___

A. 8 × 10

B. 20 + 16

C. 8 + 10

13.

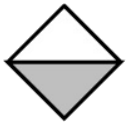

About how many gray parts to fill the whole shape?

A. 3

B. 2

C. 1

14.

How many 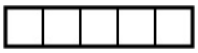 fit in

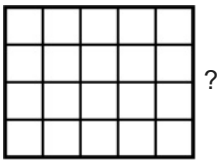

?

A. 4

B. 6

C. 5

15.

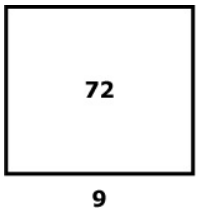

Area = 72 units^2

? = ___

A. 12

B. 8

C. 6

16.

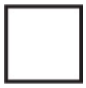

= 1

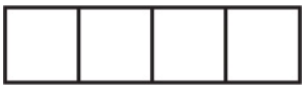

= ___

A. 2

B. 6

C. 4

© 2013 University of Oregon