Math Measurement K_1

Student Name:_____ Date:_____

1.

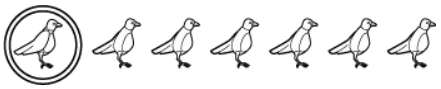

Which bird is the ring around?

A. 3rd

B. 1st

C. 2nd

2.

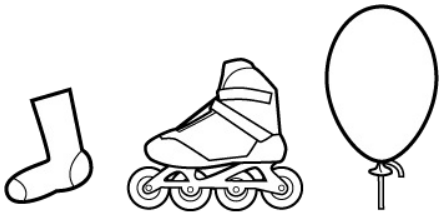

Which is heaviest?

A. 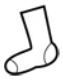

B. 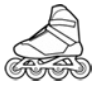

C. 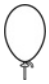

3.

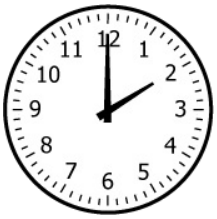

What time is it?

A. 1:00

B. 2:00

C. 3:00

4.

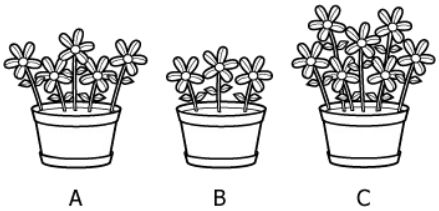

Which pot has the most flowers?

A. A

B. B

C. C

5.

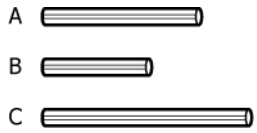

Put these straws in order from longest to shortest.

A. C, B, A

B. C, A, B

C. A, B, C

6.

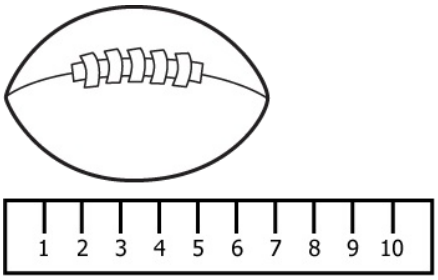

How long is the football?

A. 8 units

B. 7 units

C. 9 units

7.

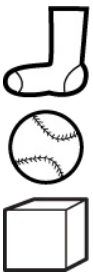

What shape is on the top?

A. 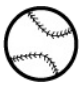

B. 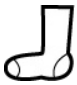

C. 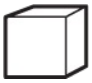

8.

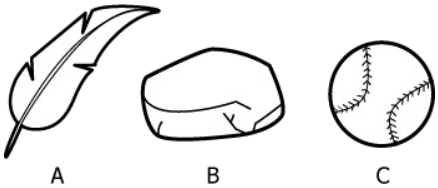

Which is lightest?

A. A

B. B

C. C

9.

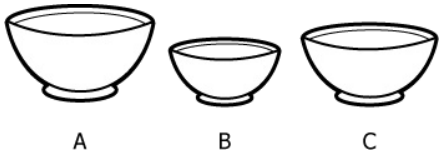

Which bowl holds the least?

A. A

B. B

C. C

10.

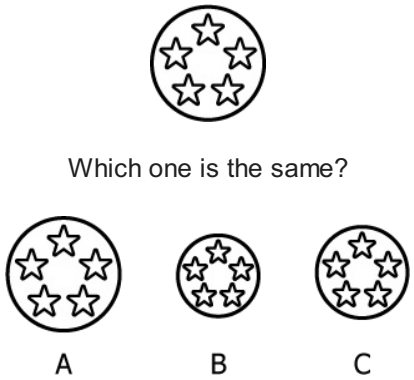

A. A

B. B

C. C

11.

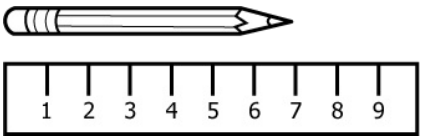

How long is the pencil?

A. 8 units

B. 7 units

C. 5 units

12.

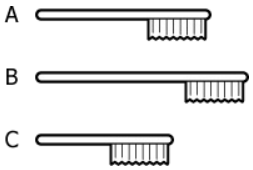

Which is shortest?

A. A

B. B

C. C

13.

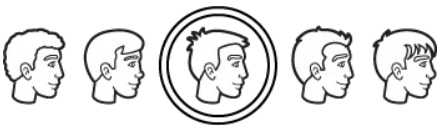

Which boy is the ring around?

A. 4th

B. 5th

C. 3rd

14.

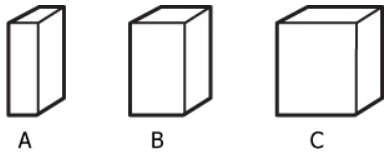

Which is thickest?

A. A

B. B

C. C

15.

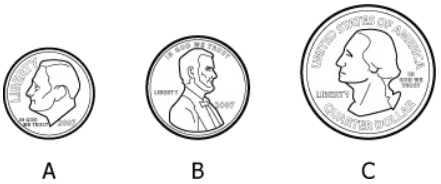

Which is a dime?

A. A

B. B

C. C

16.

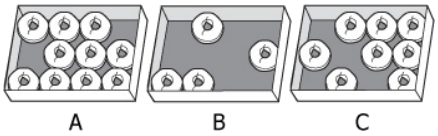

Which box has the most?

A. A

B. B

C. C

© 2013 University of Oregon