**Math Measurement K_6**

Student Name:_____ Date:_____

**1.**

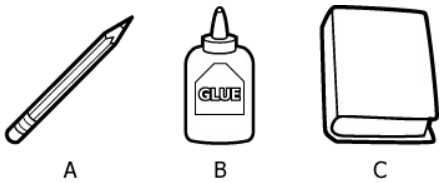


Which is heaviest?

**A.** A

**B.** B

**C.** C

**2.**

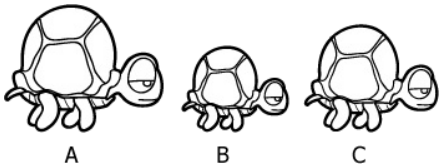


Which turtle is biggest?

**A.** A

**B.** B

**C.** C

**3.**

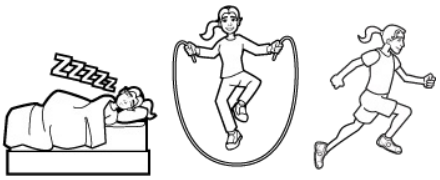

Which happens at night?

**A.** 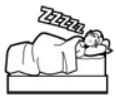

**B.** 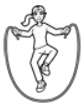

**C.** 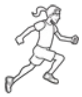

**4.**

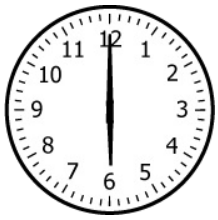


What time is it?

**A.** 12:00

**B.** 1:00

**C.** 6:00

**5.**

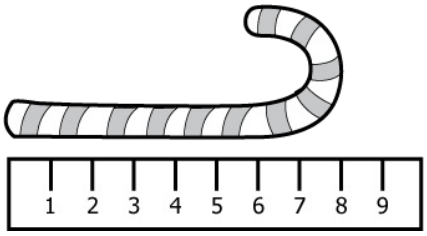


How long is the candy cane?

**A.** 9 units

**B.** 8 units

**C.** 7 units

**6.**

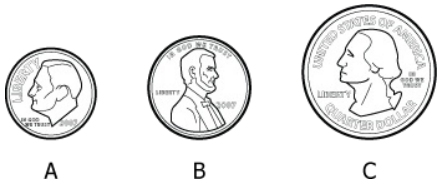


Which is a quarter?

**A.** A

**B.** B

**C.** C

**7.**

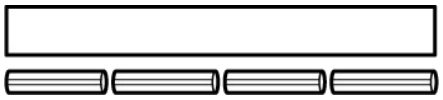

*About* how many straws long is the strip of paper?

**A.** 4

**B.** 5

**C.** 3

**8.**

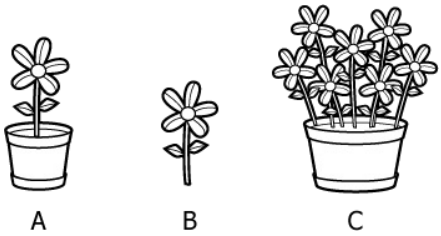


Which is lightest?

**A.** A

**B.** B

**C.** C

**9.**

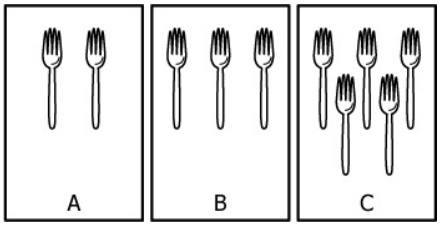


Which has the least?

**A.** A

**B.** B

**C.** C

**10.**

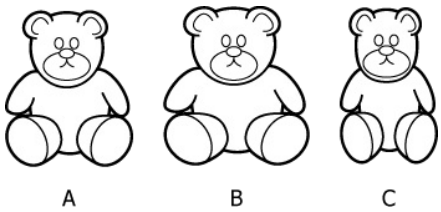


Which bear is the thinnest?

**A.** A

**B.** B

**C.** C

**11.**

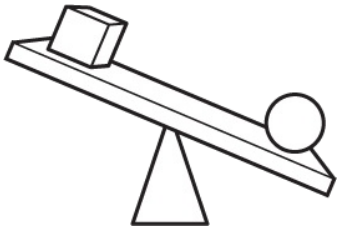

Does the box weigh more, less, or the same as the ball?

**A.** less

**B.** more

**C.** same

**12.**

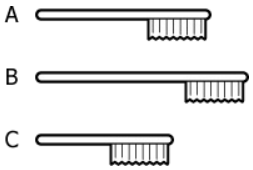


Which is shortest?

**A.** A

**B.** B

**C.** C

**13.**

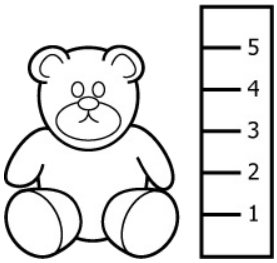

Measure Teddy.

How many units tall is Teddy?

**A.** 3 units

**B.** 4 units

**C.** 5 units

**14.**

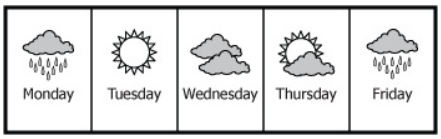


Which days had rain?

**A.** Monday & Tuesday

**B.** Monday & Thursday

**C.** Monday & Friday

**15.**

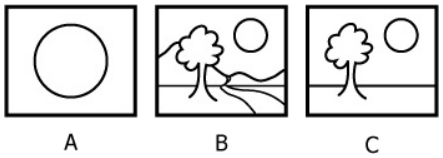


Which takes the least time to draw?

**A.** A

**B.** B

**C.** C

**16.**

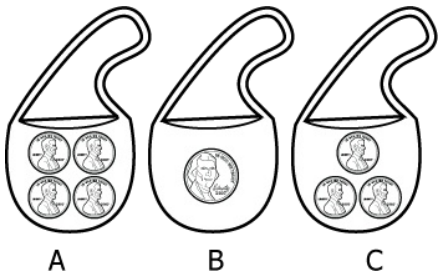


Which purse holds 3¢?

**A.** A

**B.** B

**C.** C

© 2013 University of Oregon