Math Measurement K_8

Student Name:_____ Date:_____

1.

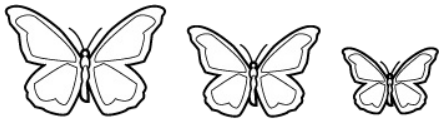

Which is biggest?

A. 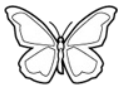

B. 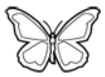

C. 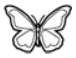

2.

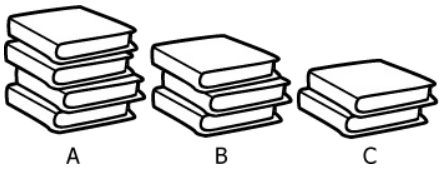

Which stack is tallest?

A. A

B. B

C. C

3.

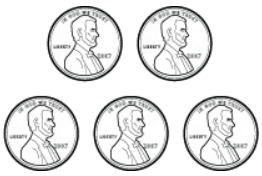

Count the money.

= ____¢

A. 4¢

B. 6¢

C. 5¢

4.

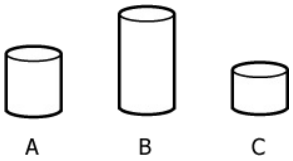

Which is largest?

A. A

B. B

C. C

5.

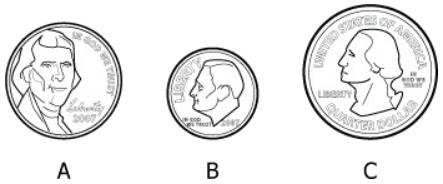

Which is a nickel?

A. A

B. B

C. C

6.

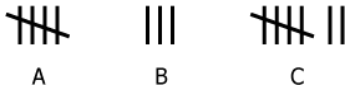

Which group has the most?

A. A

B. B

C. C

7.

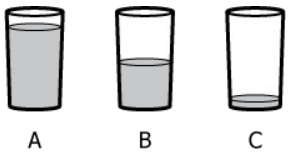

Which glass is most full?

A. A

B. B

C. C

8.

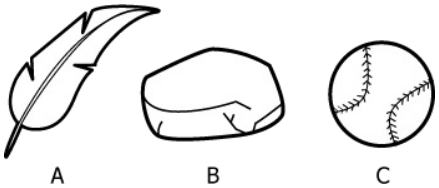

Which is lightest?

A. A

B. B

C. C

9.

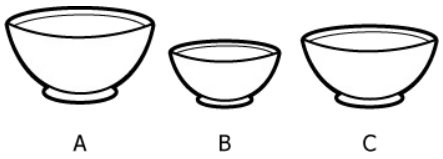

Which bowl holds the least?

A. A

B. B

C. C

10.

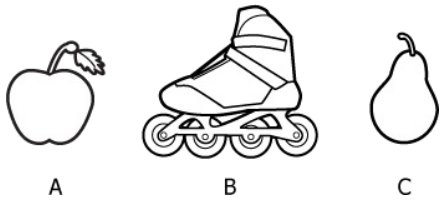

Which doesn't belong?

A. A

B. B

C. C

11.

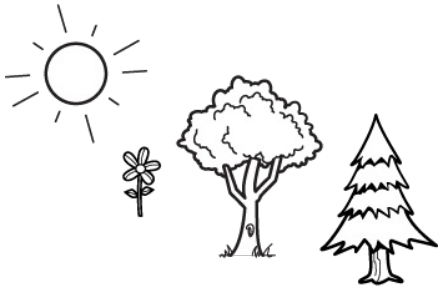

In this picture, which is closest to the sun?

A. 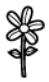

B. 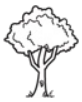

C. 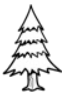

12.

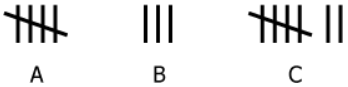

Which group has the least?

A. A

B. B

C. C

13.

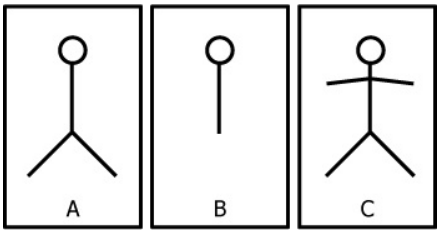

What happens first?

A. A

B. B

C. C

14.

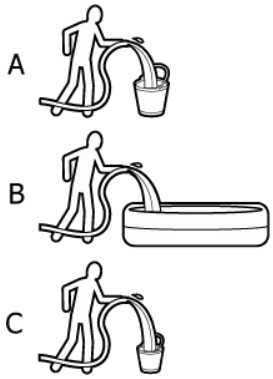

Which takes the most time to fill?

A. A

B. B

C. C

15.

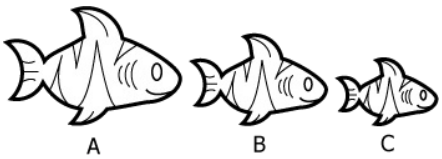

Put the fish in order from smallest to largest.

A. C, B, A

B. B, A, C

C. A, C, B

16.

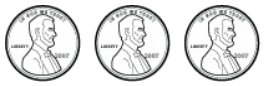

Count the money.

= ___¢

A. 3¢

B. 2¢

C. 5¢

© 2013 University of Oregon