Math Measurement K_9

Student Name:_____ Date:_____

1.

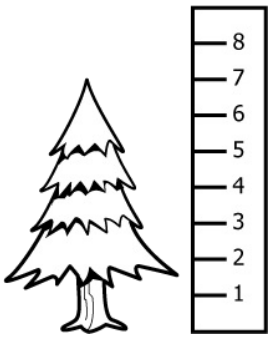

How tall is the tree?

A. 7 units

B. 2 units

C. 4 units

2.

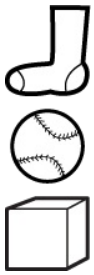

What shape is on the bottom?

A. 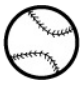

B. 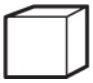

C. 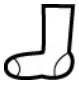

3.

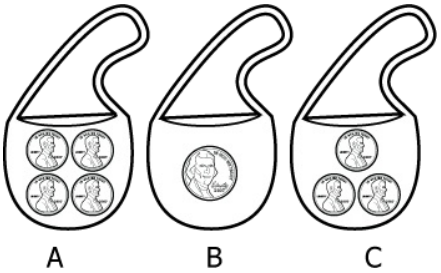

Which purse holds 4¢?

A. A

B. B

C. C

4.

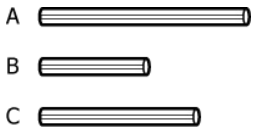

Which straw is the shortest?

A. A

B. B

C. C

5.

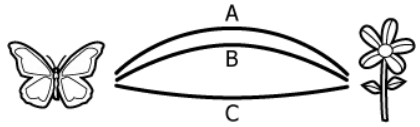

Which path is shortest?

A. A

B. B

C. C

6.

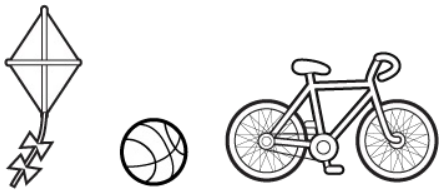

Which is lightest?

A. 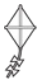

B. 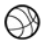

C. 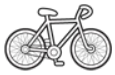

7.

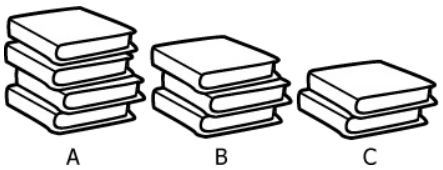

Which stack is shortest?

A. A

B. B

C. C

8.

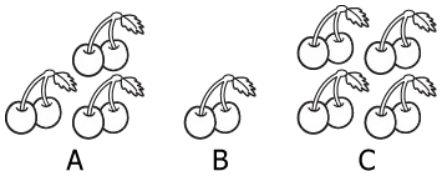

Which group has the least?

A. A

B. B

C. C

9.

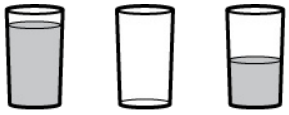

Which glass is empty?

A. 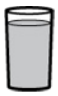

B. 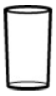

C. 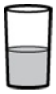

10.

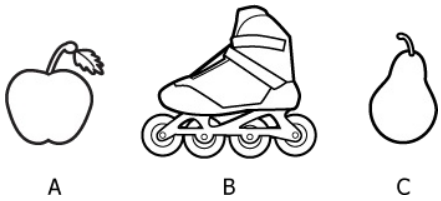

Which doesn't belong?

A. A

B. B

C. C

11.

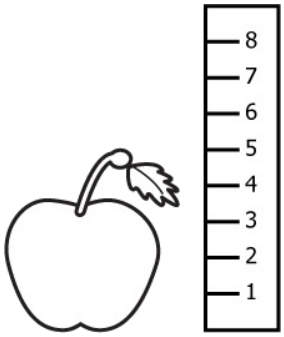

How tall is the apple?

A. 6 units

B. 5 units

C. 2 units

12.

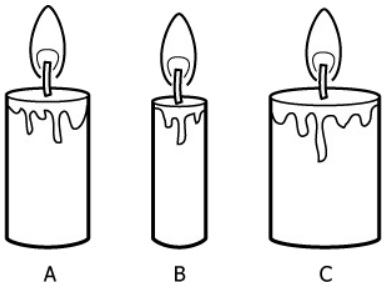

Which is thinnest?

A. A

B. B

C. C

13.

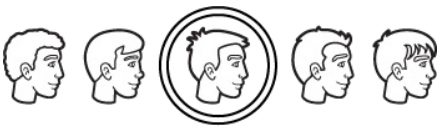

Which boy is the ring around?

A. 4th

B. 5th

C. 3rd

14.

FEBRUARY						
SUN	MON	TUE	WED	THU	FRI	SAT
	1	2	3	4	5	6
7	8	9	10	11	12	13
14	15	16	17	18	19	20
21	22	23	24	25	26	27
28						

How many Saturdays in this month?

A. 5

B. 4

C. 2

15.

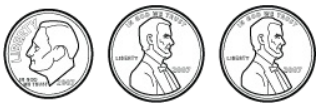

How much?

A. 8¢

B. 12¢

C. 3¢

16.

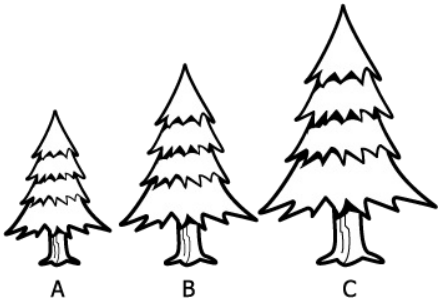

Which tree is tallest?

A. A

B. B

C. C

© 2013 University of Oregon